Cambridge International AS & A Level

Cambridge International Examinations
Cambridge International Advanced Subsidiary and Advanced Level

GEOGRAPHY **9696/31**

Paper 3 Advanced Human Options **May/June 2015**

INSERT

1 hour 30 minutes

9028914360-I

READ THESE INSTRUCTIONS FIRST

This Insert contains all the Figures and the Table referred to in the questions.

This document consists of **5** printed pages and **3** blank pages.

DC (AC/CGW) 99675/3
© UCLES 2015

CAMBRIDGE International Examinations

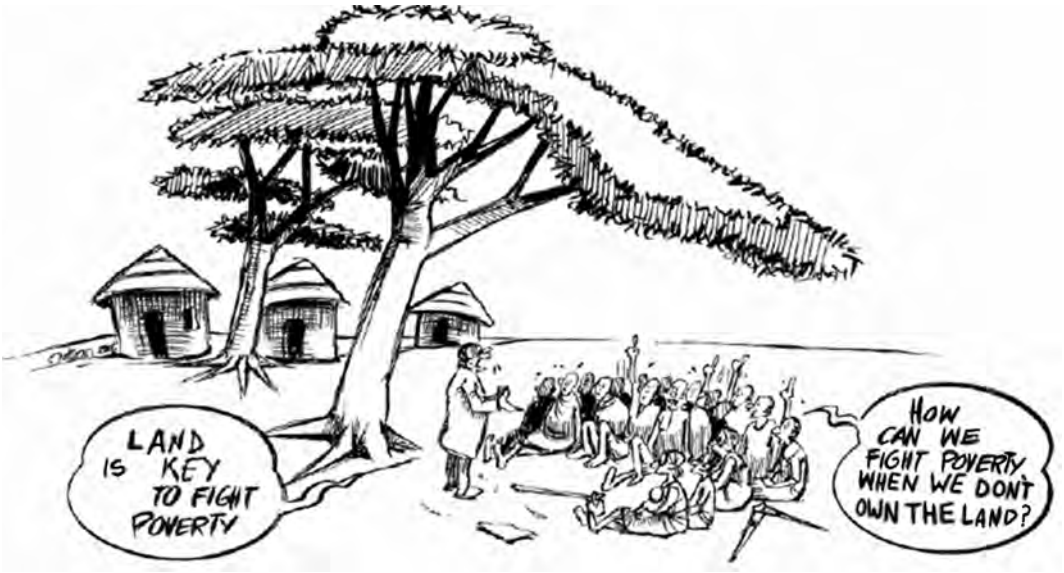

Fig. 1 for Question 1

One cartoonist's view of the importance of land tenure

Table 1 for Question 3

Percentage total energy use for selected MEDCs in Europe in 2011

country	fossil fuels	alternatives* and nuclear power	combustible renewables**
Poland	91.6	0.4	8.0
Denmark	74.1	5.1	20.8
Belgium	71.1	23.3	5.6
Norway	59.6	35.0	5.4
France	47.3	47.0	5.7
Iceland	15.6	84.4	0.0

*alternatives are sources such as HEP, geothermal and solar power.
**combustible renewables are biomass and biofuels.

Fig. 2 for Question 6

Tourism's total contribution to GDP and employment in six selected countries in Asia Pacific, 2012

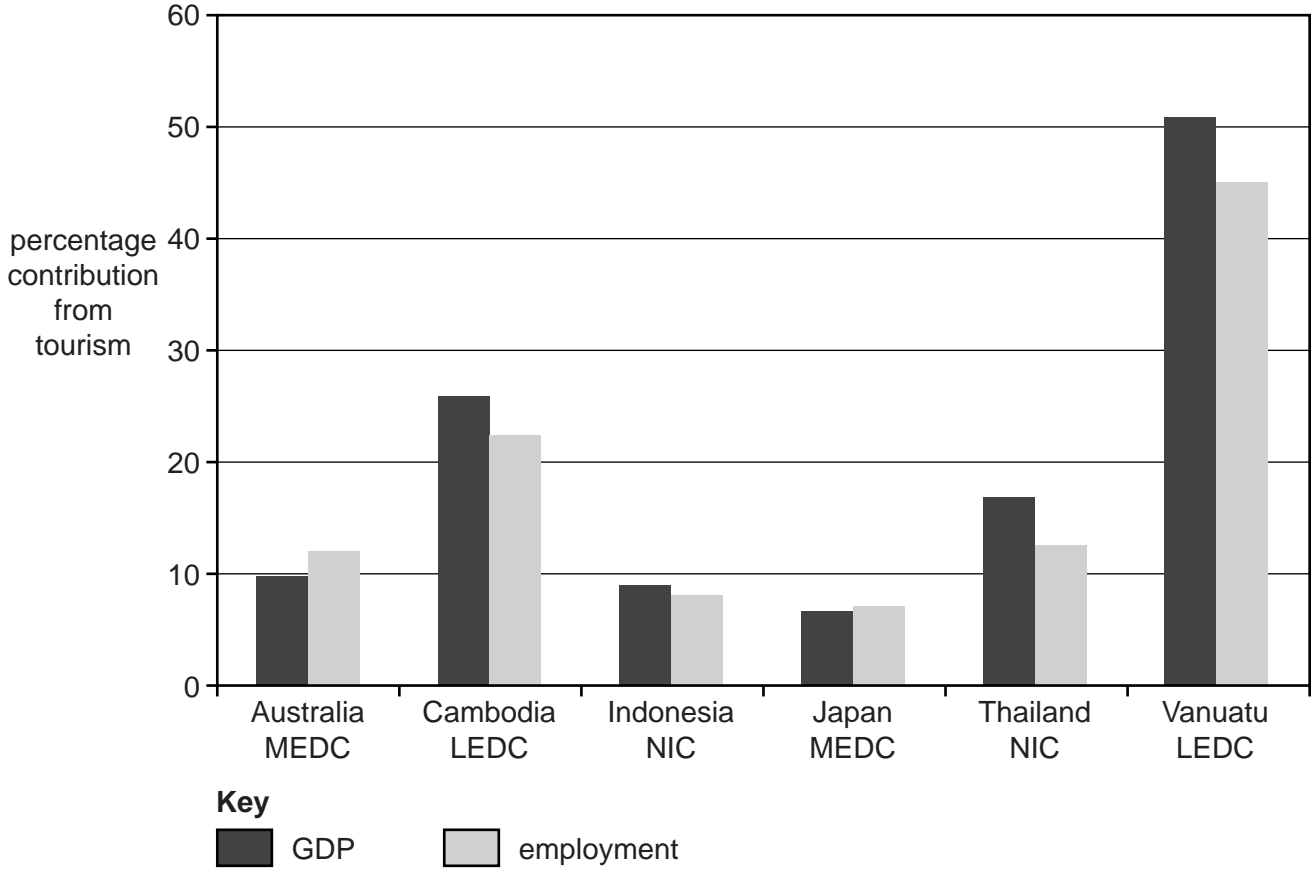

Fig. 3 for Question 7

Selected information for the car industry in China

Acquisitions

E.g. Geely, China's first private vehicle maker, took over Swedish car firm Volvo in 2010 and set up production and research and development (R&D) centres in China.

Increased Chinese market

Volkswagen (German TNC) and General Motors (TNC in USA) had China as their largest market for cars by 2010.

Annual car production

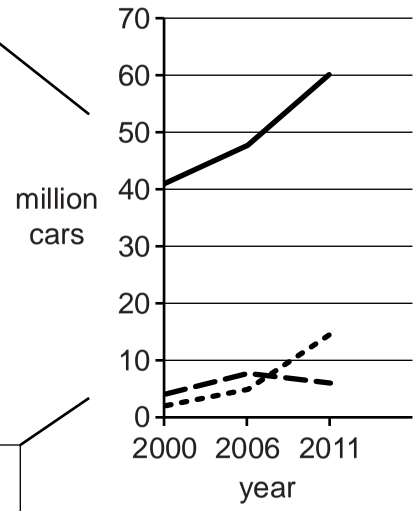

New joint ventures

These have developed between Chinese and foreign car companies.

Commitments made by China to the World Trade Organization (WTO) before joining in 2001

- to greatly reduce tariffs on imported vehicles and vehicle parts
- to remove quotas on most imported vehicles
- to allow foreign investment to enter the car industry

Key

- World
- USA
- China

Increased exports of cars from China

2000	15 000
2010	560 000

© UCLES 2015

PMT

BLANK PAGE

© UCLES 2015

BLANK PAGE

© UCLES 2015

BLANK PAGE

Permission to reproduce items where third-party owned material protected by copyright is included has been sought and cleared where possible. Every reasonable effort has been made by the publisher (UCLES) to trace copyright holders, but if any items requiring clearance have unwittingly been included, the publisher will be pleased to make amends at the earliest possible opportunity.

To avoid the issue of disclosure of answer-related information to candidates, all copyright acknowledgements are reproduced online in the Cambridge International Examinations Copyright Acknowledgements Booklet. This is produced for each series of examinations and is freely available to download at www.cie.org.uk after the live examination series.

Cambridge International Examinations is part of the Cambridge Assessment Group. Cambridge Assessment is the brand name of University of Cambridge Local Examinations Syndicate (UCLES), which is itself a department of the University of Cambridge.

© UCLES 2015